Name _____ Date _____

Linear Equations

Graph each equation.

1.

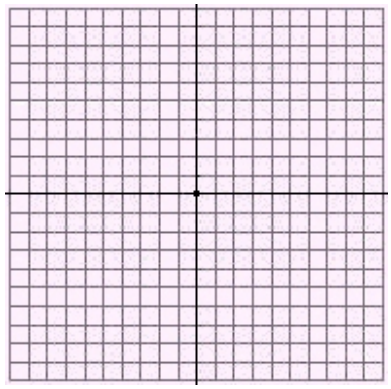

$y = 2x - 8$

2.

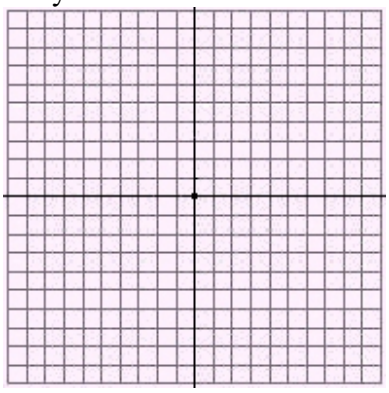

$x + y = -2$

3.

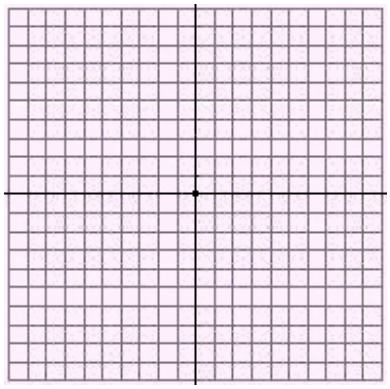

$x = 1y - 6$

4.

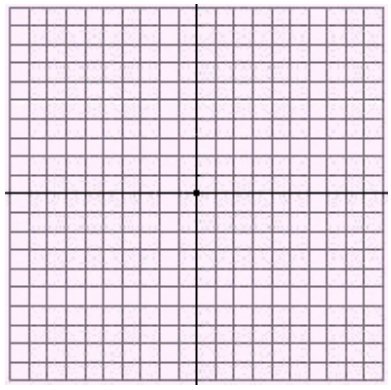

$y = -8$

5.

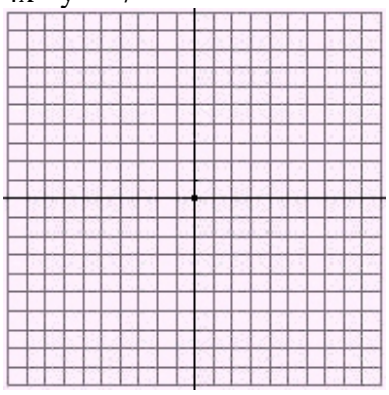

$4x - y = -7$

6.

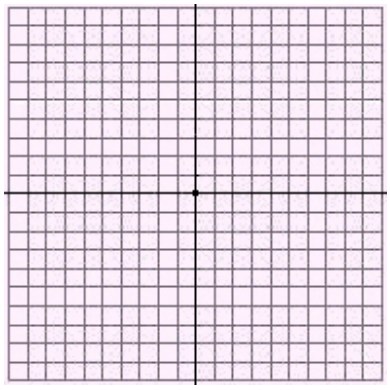

$y = -3x - 1$