Name : _____ Score : _____

Teacher : _____ Date : _____

Reading Bar Graphs

Answer the following questions based off the bar graph.

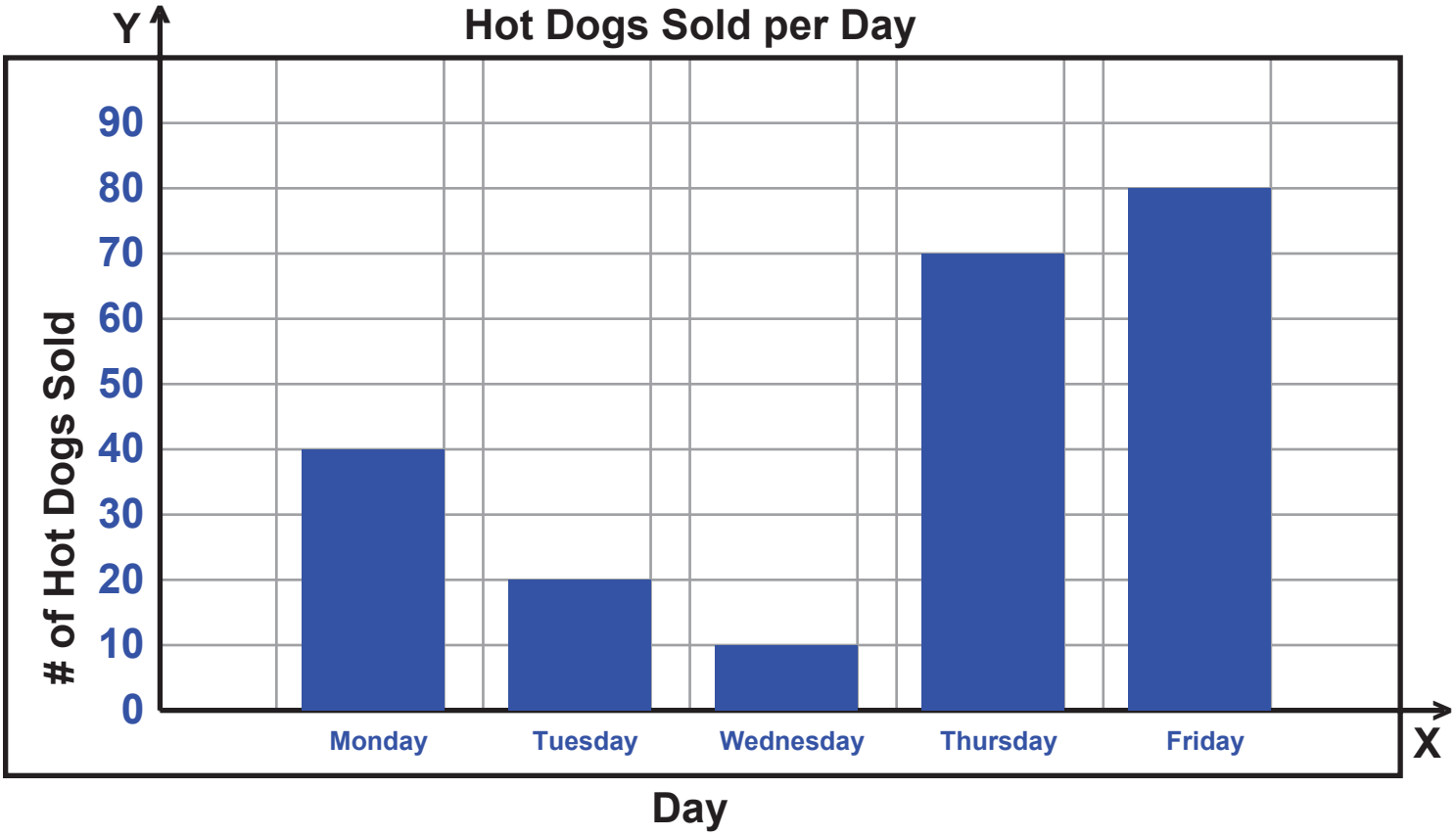

How many hot dogs were sold on Friday? _____

How many hot dogs were sold on Thursday? _____

Did the number of hot dogs sold increase or decrease between Tuesday and Wednesday? _____

Were more hot dogs sold in Tuesday or Monday? _____

Which day had the fewest number of hot dogs sold? _____

Math-Aids.Com
Graph Worksheets

Name : _____ Score : _____

Teacher : _____ Date : _____

Reading Bar Graphs

Answer the following questions based off the bar graph.

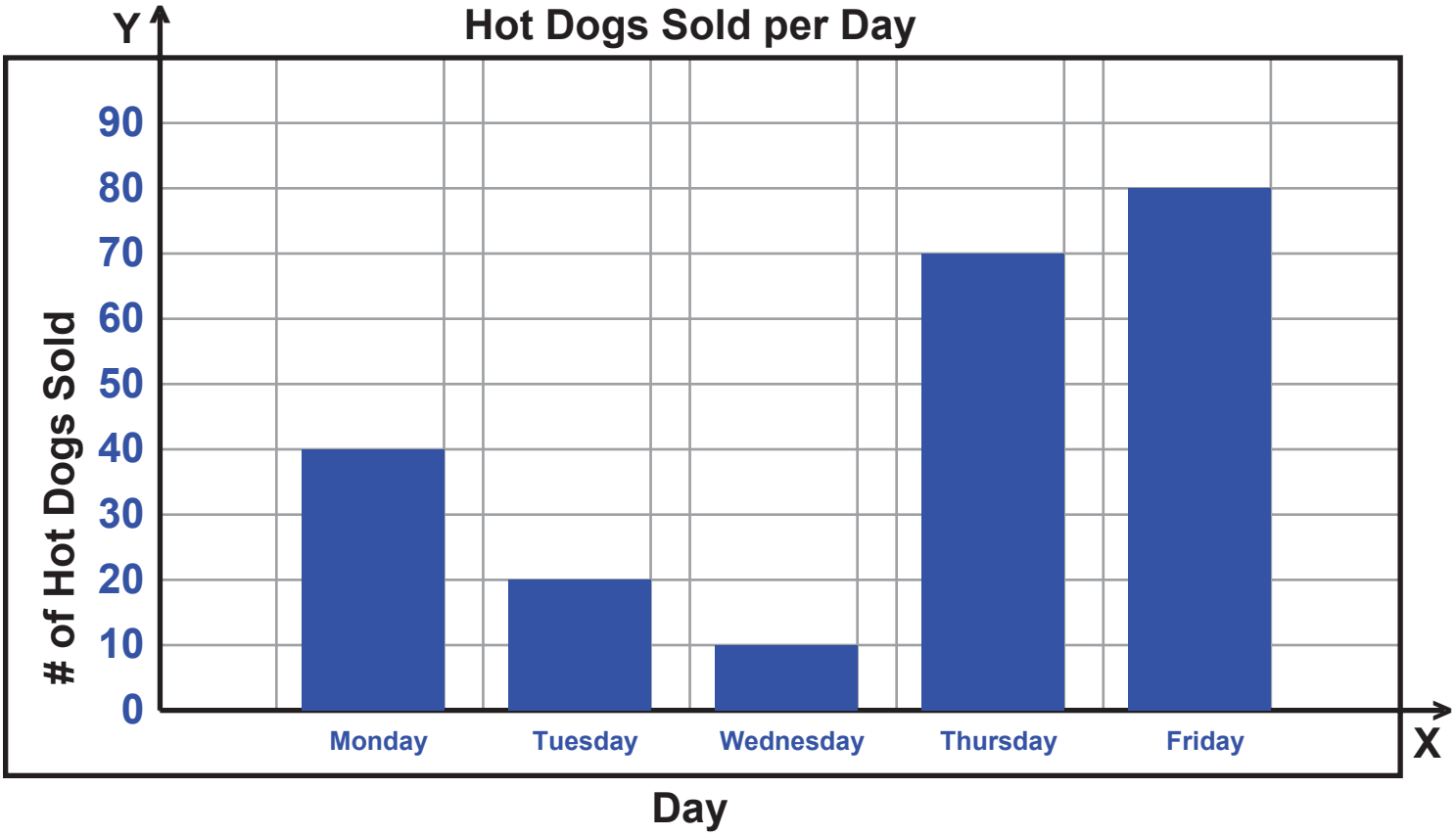

How many hot dogs were sold on Friday? 80

How many hot dogs were sold on Thursday? 70

Did the number of hot dogs sold increase or decrease between Tuesday and Wednesday? Decrease

Were more hot dogs sold in Tuesday or Monday? Monday

Which day had the fewest number of hot dogs sold? Wednesday

Math-Aids.Com
Graph Worksheets