Name

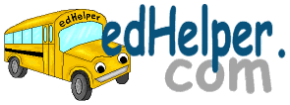

Date

Polygons

Write down the name for each polygon.

Enter answers in text boxes.

1. 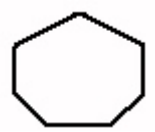 **Heptagon**	2. 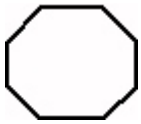
3. 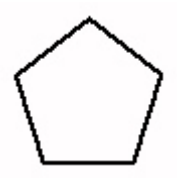	4. 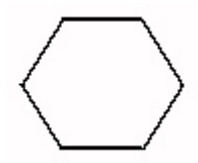
5. 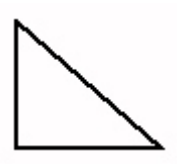	6. 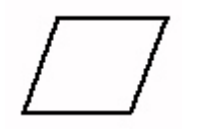
7. 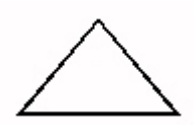	8. 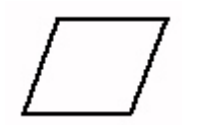
9. 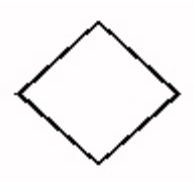	10. 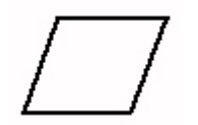
11. 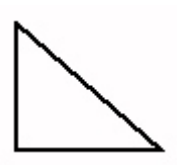	12. 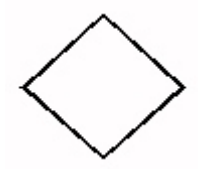

Reset Form