Name

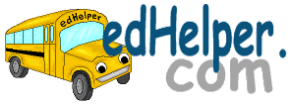

Date

Classify Triangles

Classify each triangle as isosceles, scalene, or equilateral and as right, acute, or obtuse.

1. 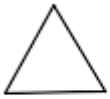	2. 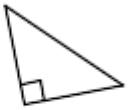	3. 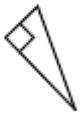	4. 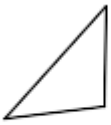
5. 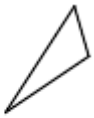	6. 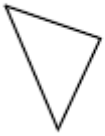	7. 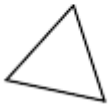	8. 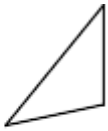
9. 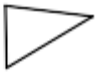	10. 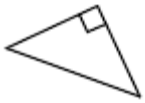	11. 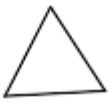	12. 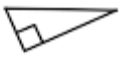
13. 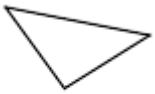	14. 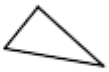	15. 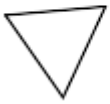	16. 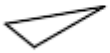

Enter answers in text boxes.

Reset Form