Name : _____ Score : _____

Teacher : _____ Date : _____

Reading Bar Graphs

Answer the following questions based off the bar graph.

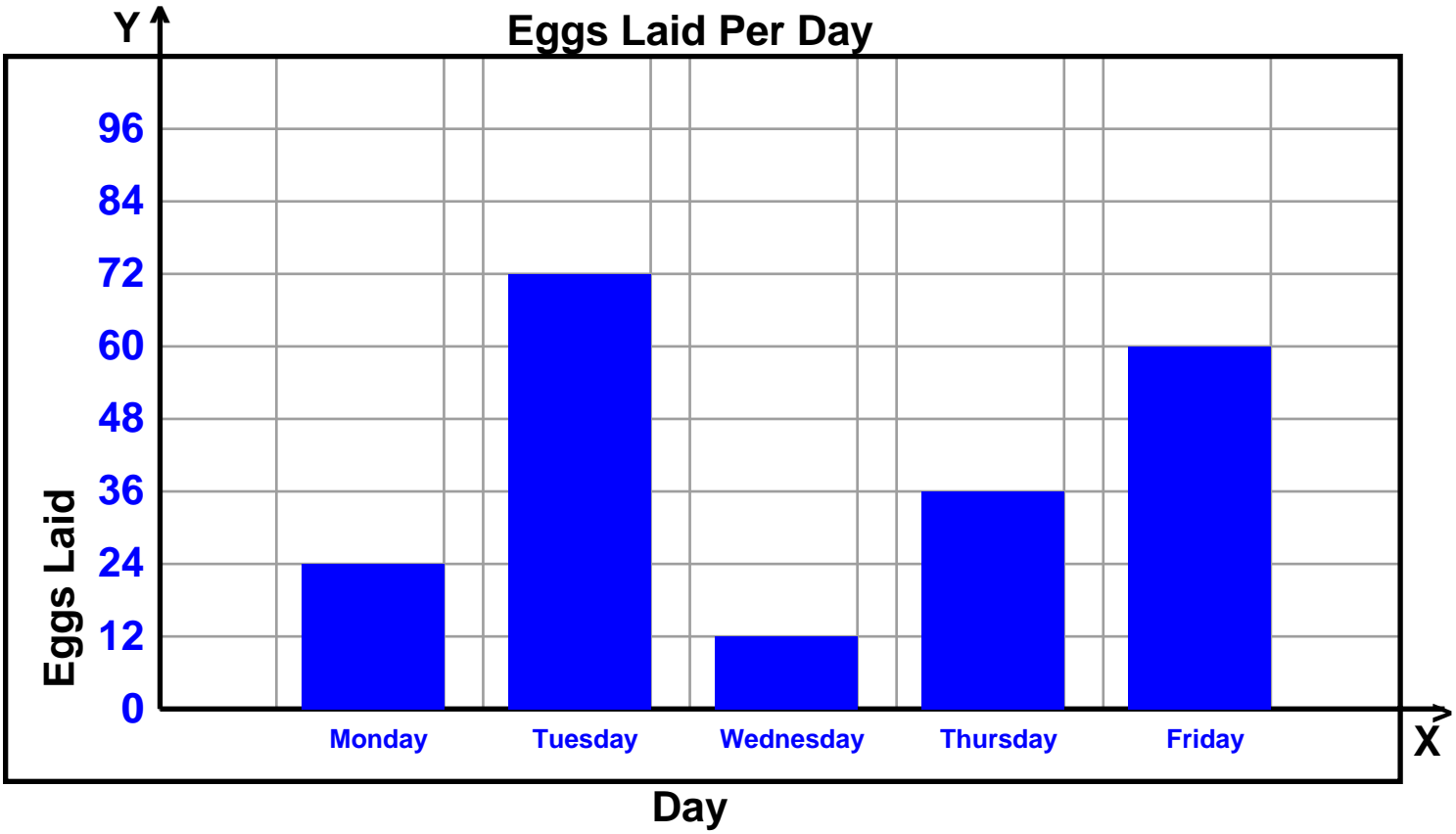

How many eggs were laid on Thursday? _____

How many eggs were laid on Monday? _____

Did the number of eggs laid increase or decrease between Monday and Tuesday? _____

Were more eggs laid on Wednesday or Friday? _____

Which day had the fewest number of eggs laid? _____

Math-Aids.Com
Graph Worksheets

Name : _____ Score : _____

Teacher : _____ Date : _____

Reading Bar Graphs

Answer the following questions based off the bar graph.

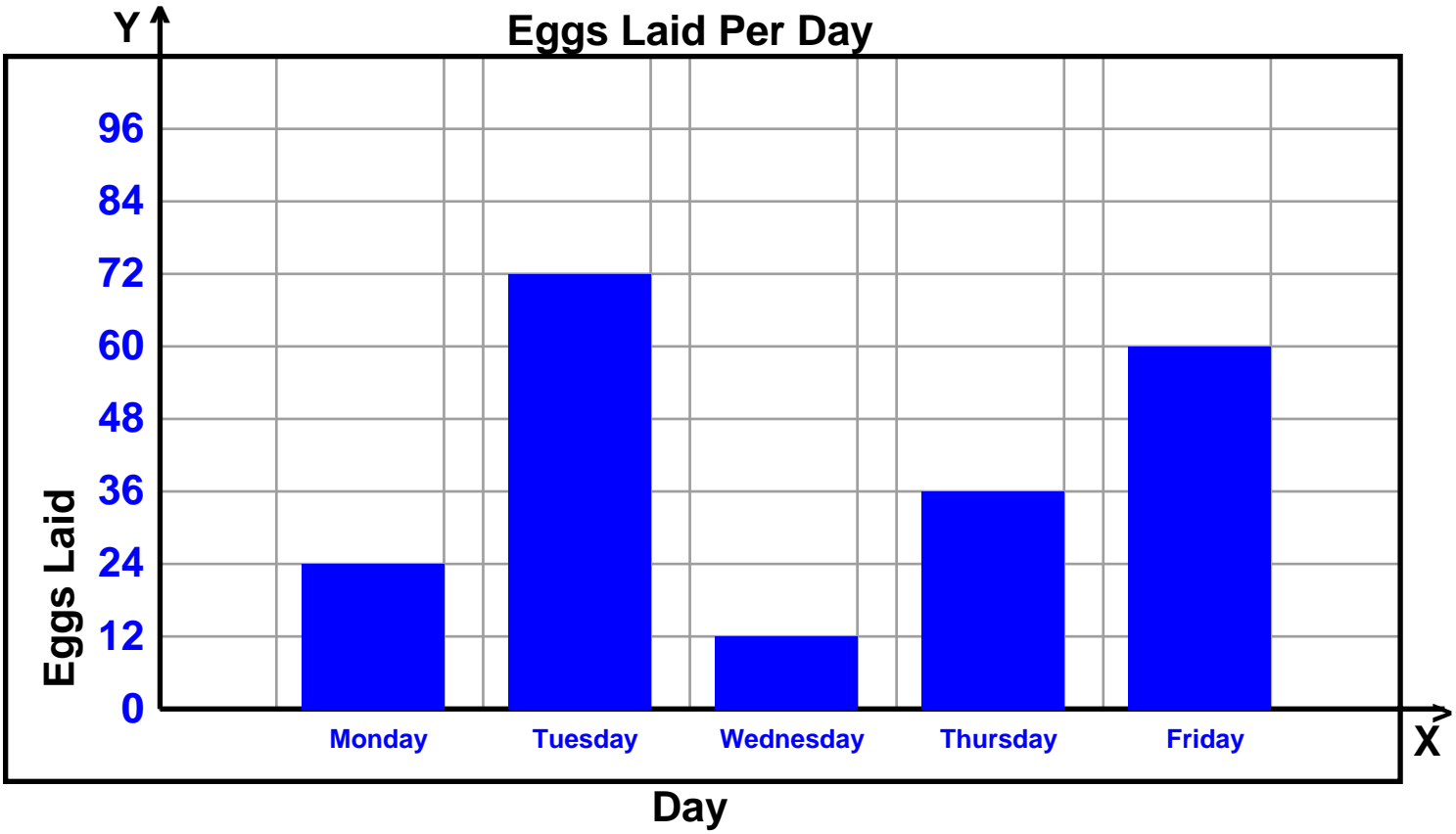

How many eggs were laid on Thursday? 36

How many eggs were laid on Monday? 24

Did the number of eggs laid increase or decrease between Monday and Tuesday? Increase

Were more eggs laid on Wednesday or Friday? Friday

Which day had the fewest number of eggs laid? Wednesday

Math-Aids.Com
Graph Worksheets