Name _____ Date _____

Bar Graphs

Complete.

Enter answers in text boxes.

1.

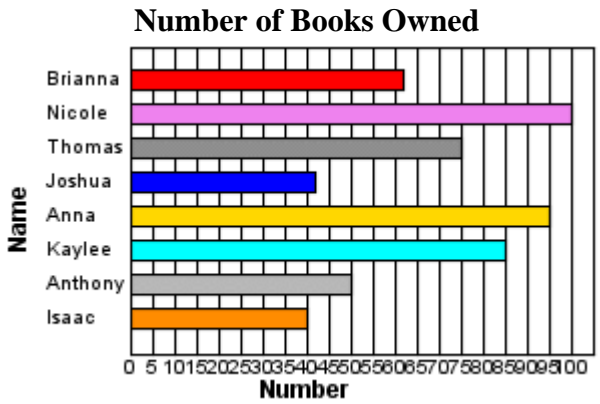

a. If Anthony gave five books to Thomas, how many books would Thomas have?

_____

b. Which of the children own at least 75 books?

_____

c. Brianna received six books on her birthday. On the same day, Brianna gave Kaylee seven books. How many books does Brianna have?

_____

2.

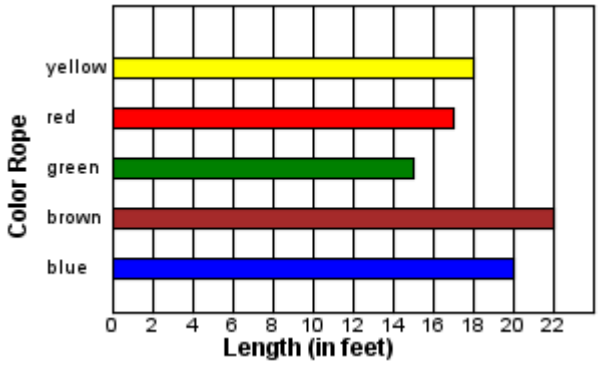

a. What is the difference between the lengths of the blue rope and the yellow rope?

_____

b. Which piece of rope is 17 yards long?

_____

c. Which piece or pieces of rope are more than 17 feet long but less than 21 feet long?

_____

3.

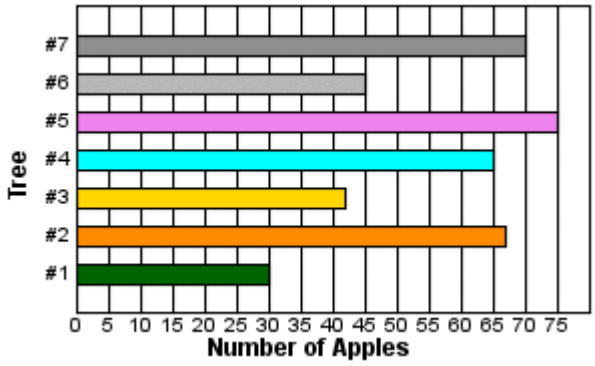

a. How many fewer apples were picked from #6 than from #4?

_____

b. How many more apples were picked from #4 than from #6?

_____

c. There were twenty-eight more apples picked from tree #7 than from tree ____.

_____

Reset Form