Name _____ Date _____

Classify Angles

Classify each angle as *acute*, *obtuse*, *straight*, or *right*.

1. 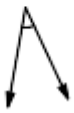 _____	2. 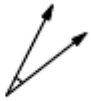 _____	3. 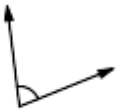 _____	4. 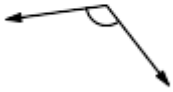 _____
5. 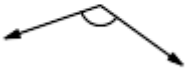 _____	6. 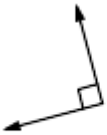 _____	7. 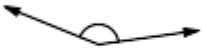 _____	8. 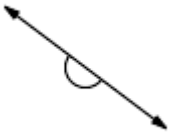 _____
9. 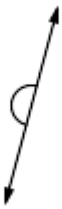 _____	10. 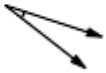 _____	11. 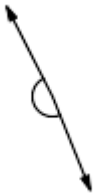 _____	12. 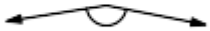 _____
13. 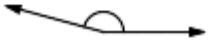 _____	14. 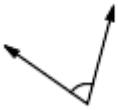 _____	15. 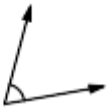 _____	16. 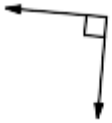 _____

Enter answers in blanks.

Reset Form