

Absolute

vs.

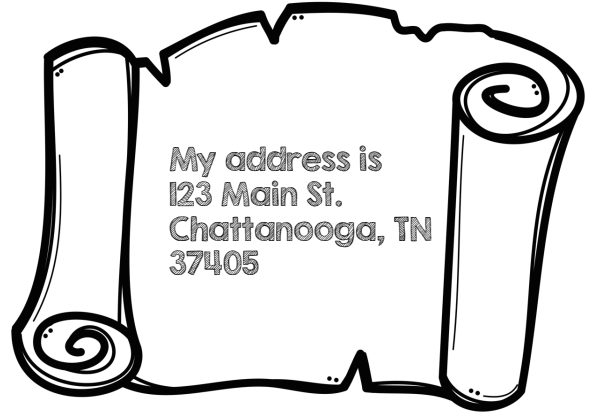
Relative

Location

Sorting Interactive Notebook Activity



Directions: Glue the Absolute and Relative maps at the top of the page. Read the maps and decide if they tell an absolute or relative location and glue them under the correct map.

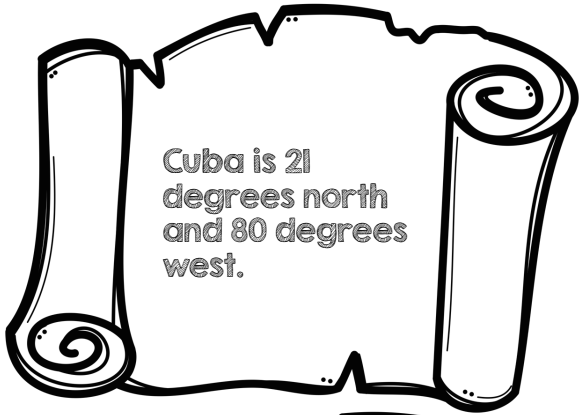




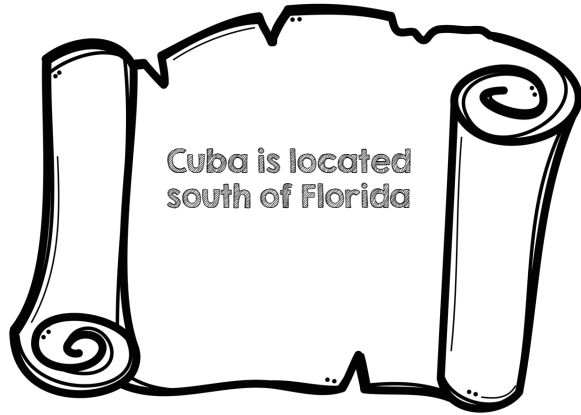
The store I need to go to is next door to Walmart.




The store's address is 599 W. Elm Street in Tyler, Texas



Cuba is 21 degrees north and 80 degrees west.



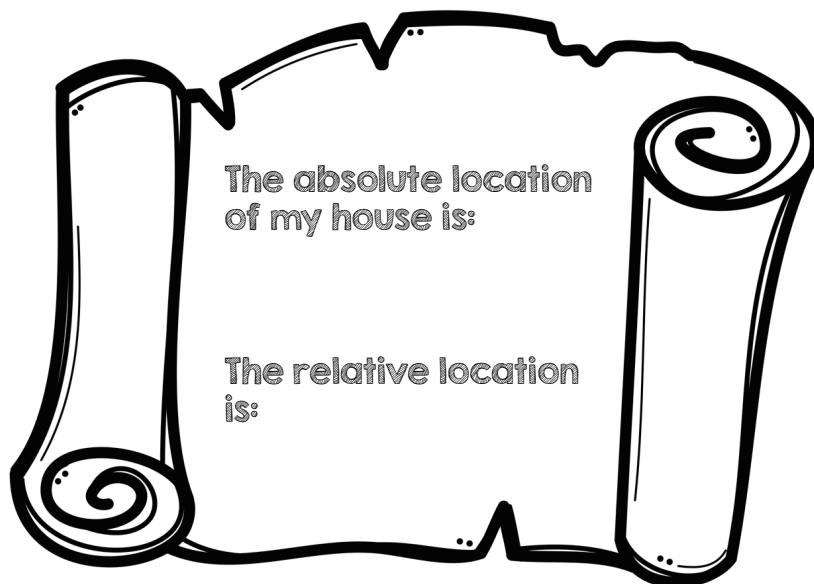
Cuba is located south of Florida



The concert is right outside of Knoxville, TN



Our school is located at 5643 Sunny Street in Atlanta Ga.



The absolute location of my house is:

The relative location is: