Name _____ Date _____

Perimeter

Enter answers in text boxes.

Find the perimeter of each shape by using a centimeter ruler.

1.

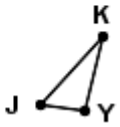

2.

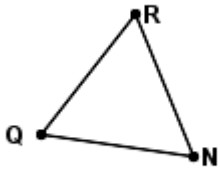

3.

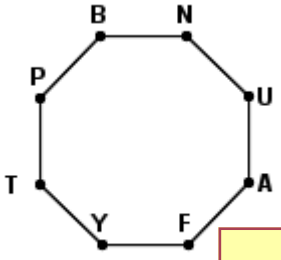

4.

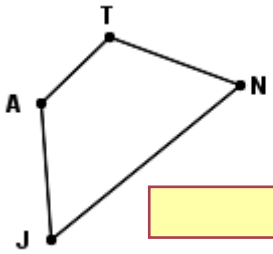

5.

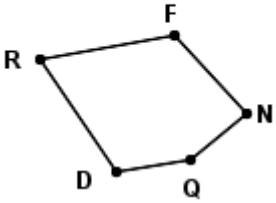

6.

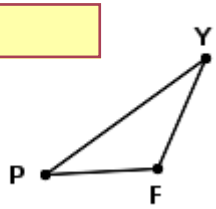

7.

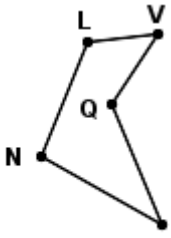

8.

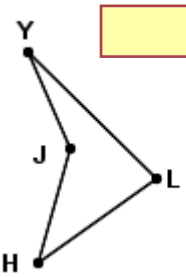

9.

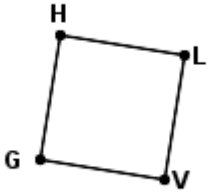

10.

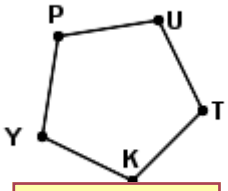

11.

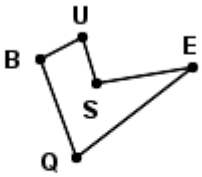

12.

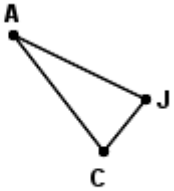

Reset Form