Quizizz

Quiz - Arcs and Central Angles

Name : _____

Class : _____

Date : _____

1. Which is true of a major arc?

- [ ] a) Forms half a circle.
- [ ] b) Forms a whole circle.
- [ ] c) Measures greater than 180 degrees.
- [ ] d) Measures less than 180 degrees.

2.

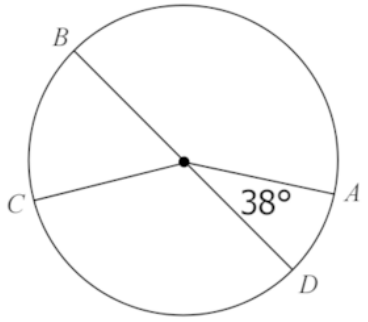

What is the measure of arc AB?

- [ ] a) 140
- [ ] b) 142
- [ ] c) 180
- [ ] d) 153

3.

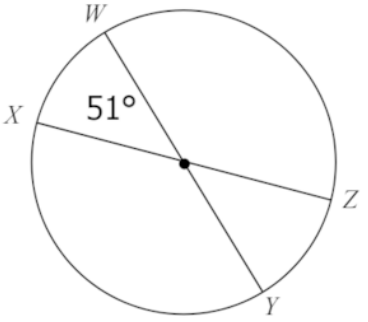

What is the measure of arc WYZ?

- [ ] a) 231
- [ ] b) 255
- [ ] c) 168
- [ ] d) 200

4.

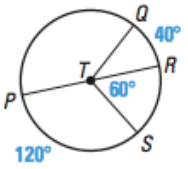

What is the measure of ∠PTQ?

- [ ] a) 100°
- [ ] b) 140°
- [ ] c) 180°
- [ ] d) 120°

5.

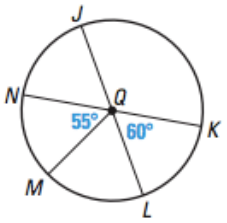

What is the measure of arc JK?

- [ ] a) 55°
- [ ] b) 60°
- [ ] c) 120°
- [ ] d) 135°

6.

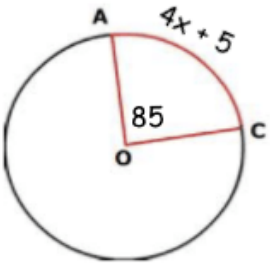

Solve for x.

- [ ] a) 5
- [ ] b) 20
- [ ] c) 40
- [ ] d) 85

7.

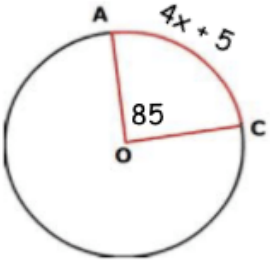

Solve for x.

- [ ] a) 5
- [ ] b) 20
- [ ] c) 40
- [ ] d) 85

8.

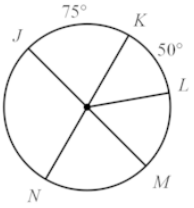

$m\widehat{MN}$

A) 76° B) 75°
C) 70° D) 89°

- [ ] a) A
- [ ] b) B
- [ ] c) C
- [ ] d) D

9.

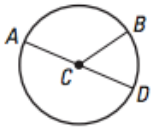

Name a minor arc

- [ ] a) AD
- [ ] b) ADB
- [ ] c) AB
- [ ] d) CD

10.

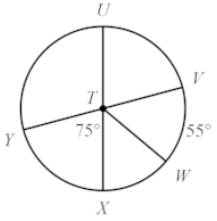

$m\angle UTW$

A) 130° B) 124°
C) 60° D) 141°

- [ ] a) A
- [ ] b) B
- [ ] c) C
- [ ] d) D

Answer Key

1. c
2. b
3. a
4. b
5. c
6. b
7. b
8. b
9. c
10. a